Finding your way from the music

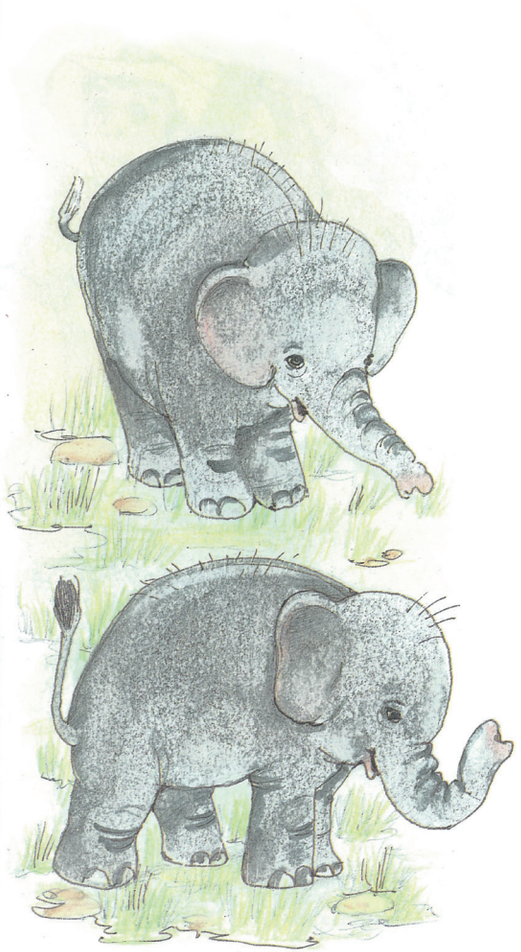

1 Music is written on a **stave** or **staff**.
It has five lines with four spaces in between.

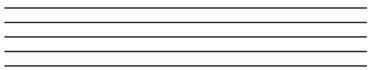

2 Notes are written on the **lines** or in the **spaces**.

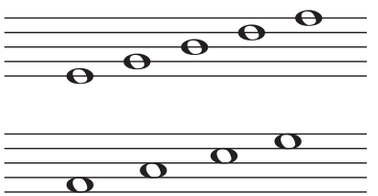

3 High notes are written in the **treble clef**.
(Right hand.)

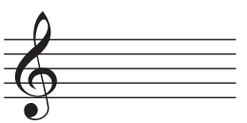

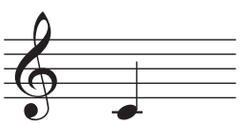

4 **Middle C** has its very own line.
In the treble clef it is **below** the stave.

5 The right hand plays high notes.

Hold up your right hand.
Point to your 3rd finger.
Point to your 1st finger.
Point to your 5th finger.
Point to your 2nd finger.
Point to your 4th finger.

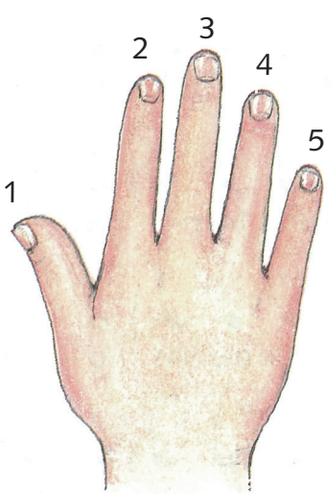

If two notes of the same pitch are joined by a curve

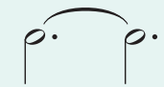

or

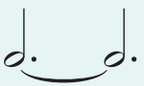

this is called a **TIE**.

Play the first note and hold it on for the value of the second note.

Rowing

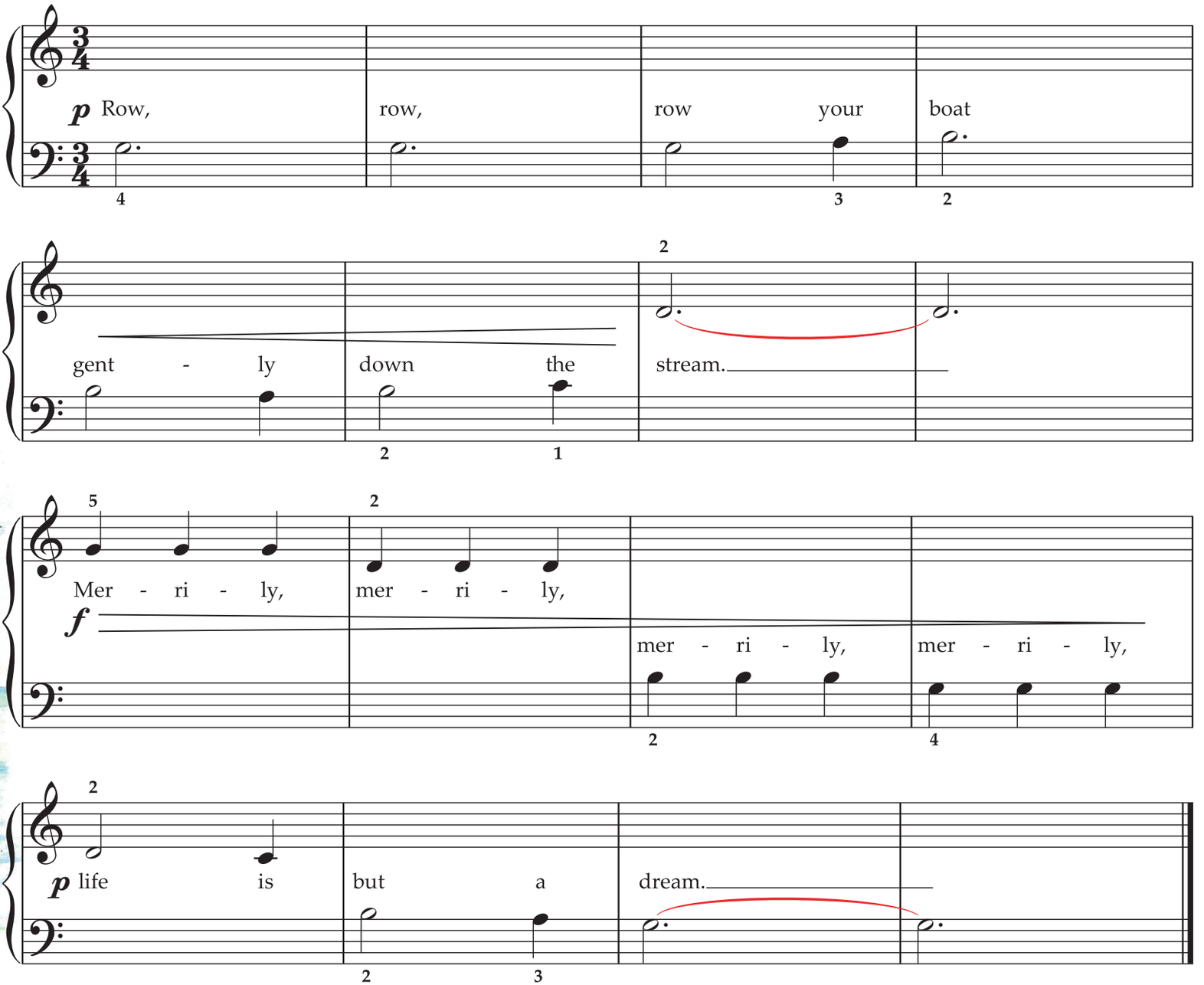

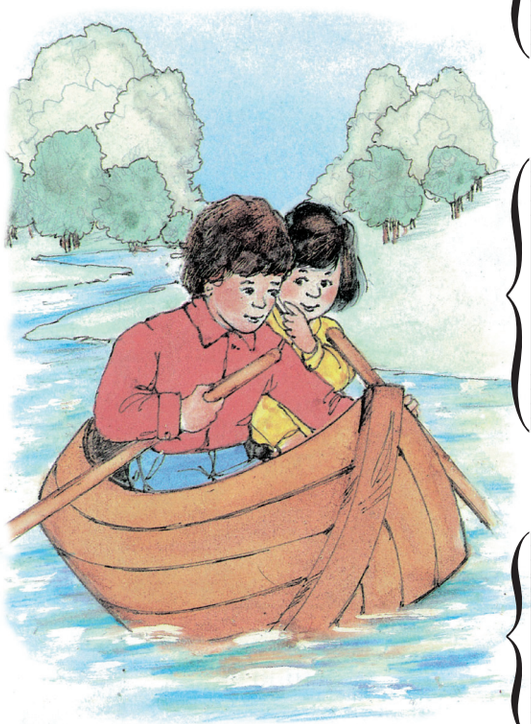

Happy birthday *duet*

Fill in your name in bar 6.

Primo

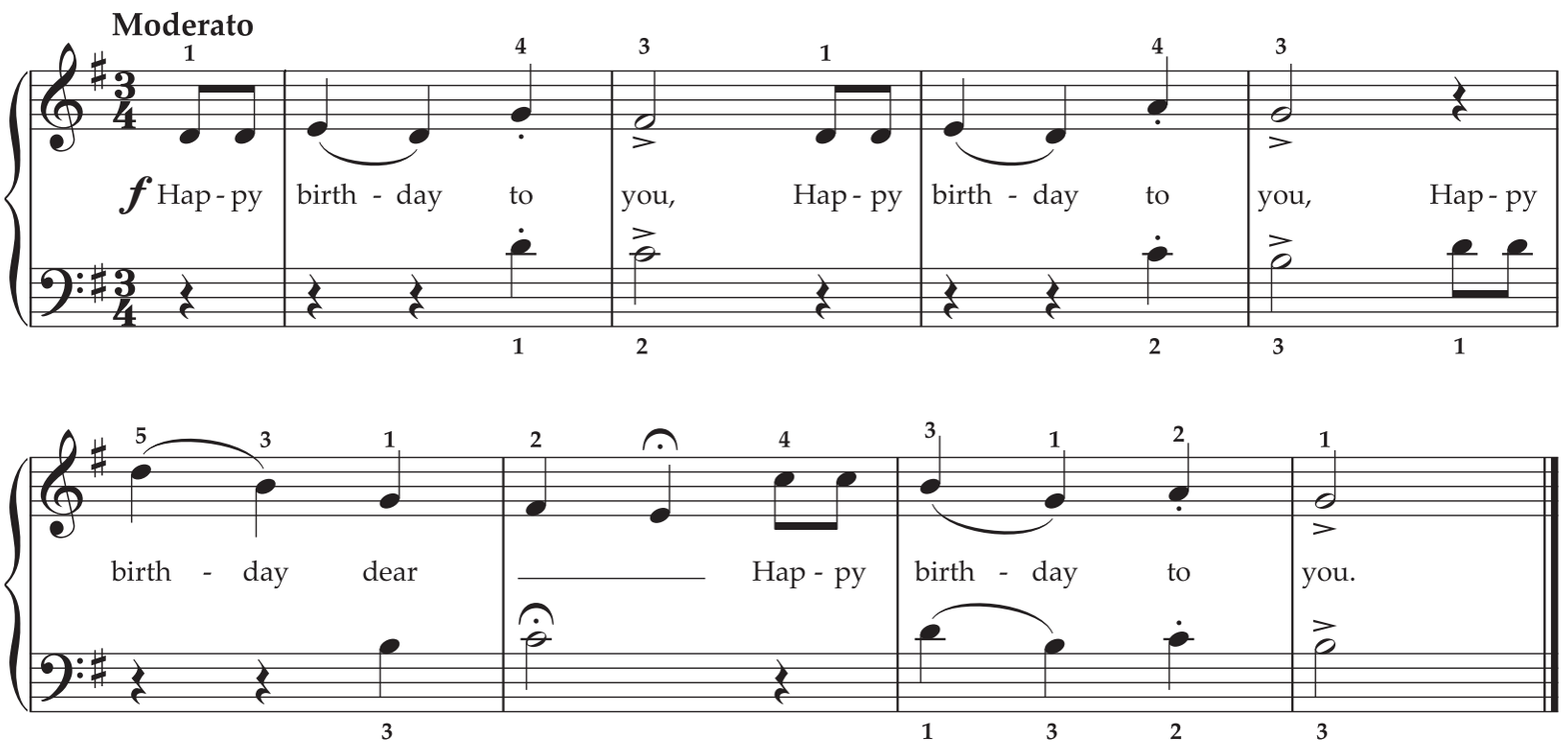

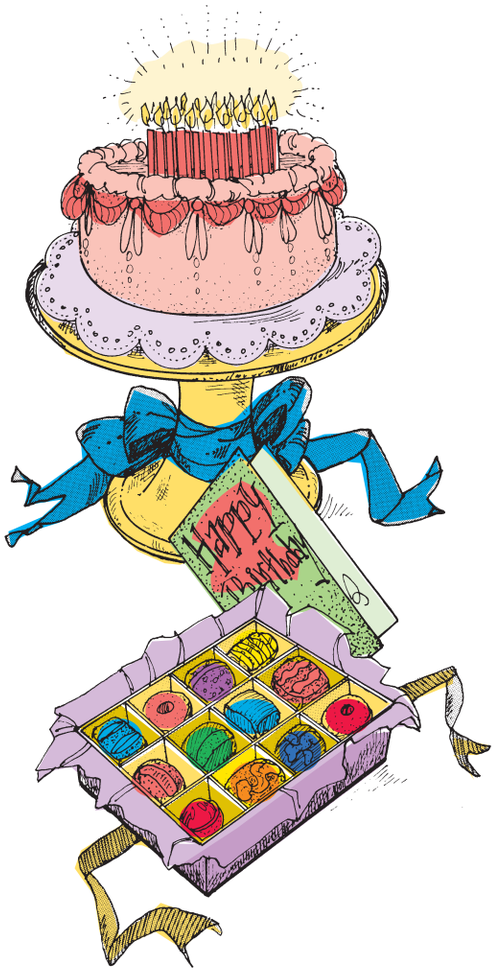

Secondo

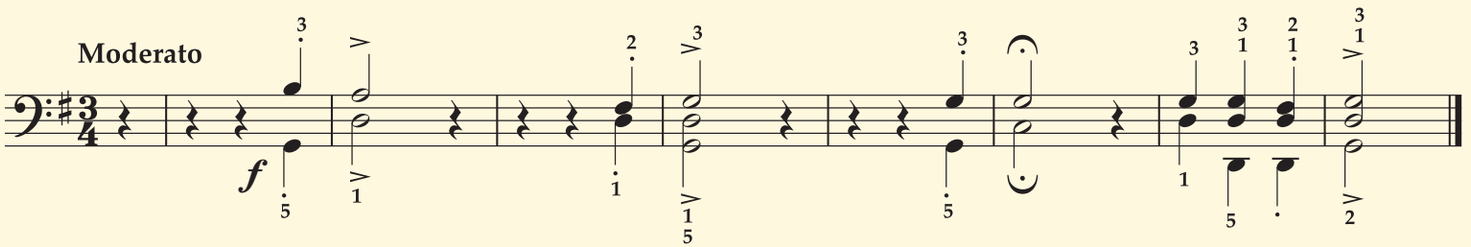

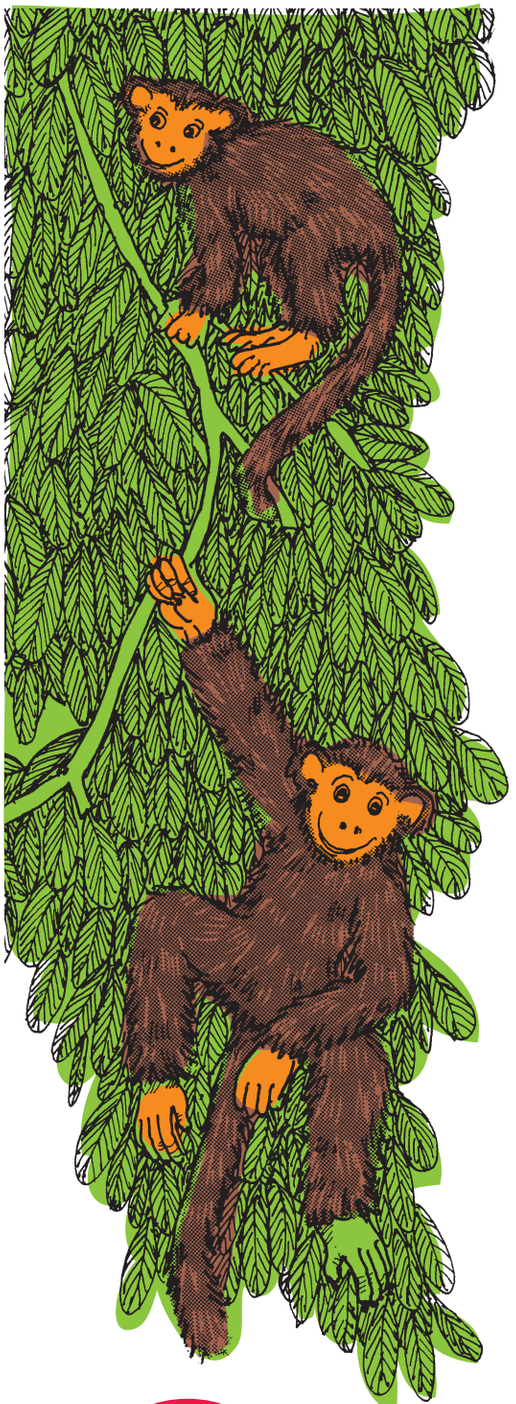

Monkey puzzles 2

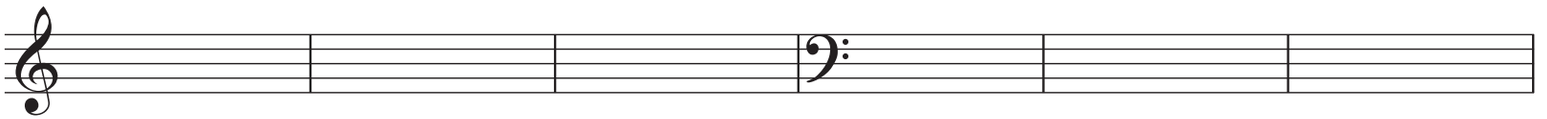

1 Write these notes:

crotchet top D | quaver A | minim F♯ | crotchet B♭ | semibreve top D | dotted crotchet E

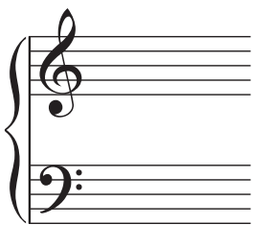

2 Write the key signature of F major:

3 Now write some:

sharps

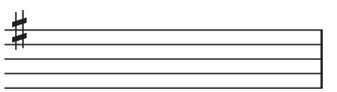

flats

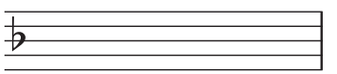

naturals

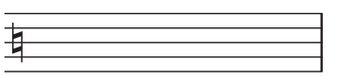

4 Mark the B♭s in this piece:

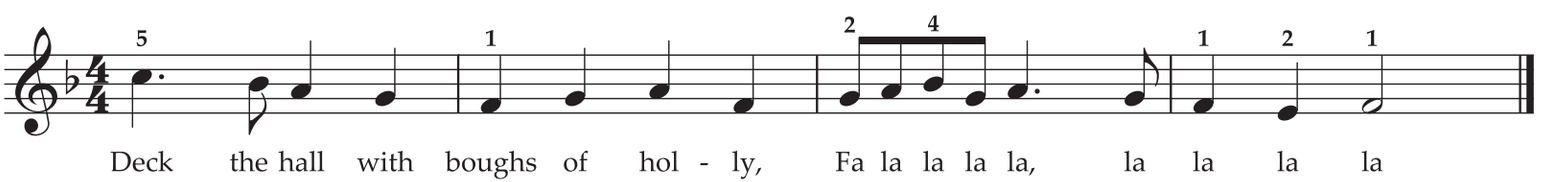

5 Finger these pieces. Do you recognise the tunes?

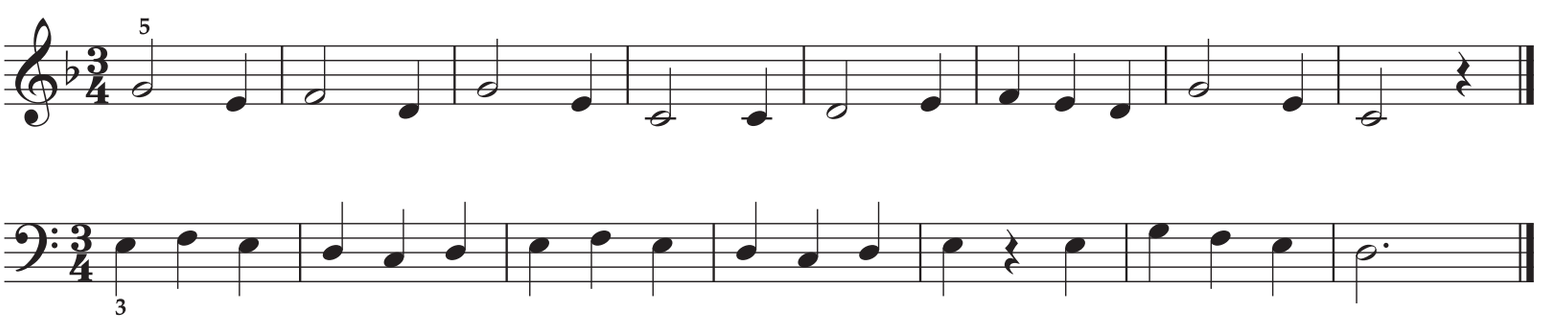

6 Use the music notes to write in the missing letters to make these sentences:

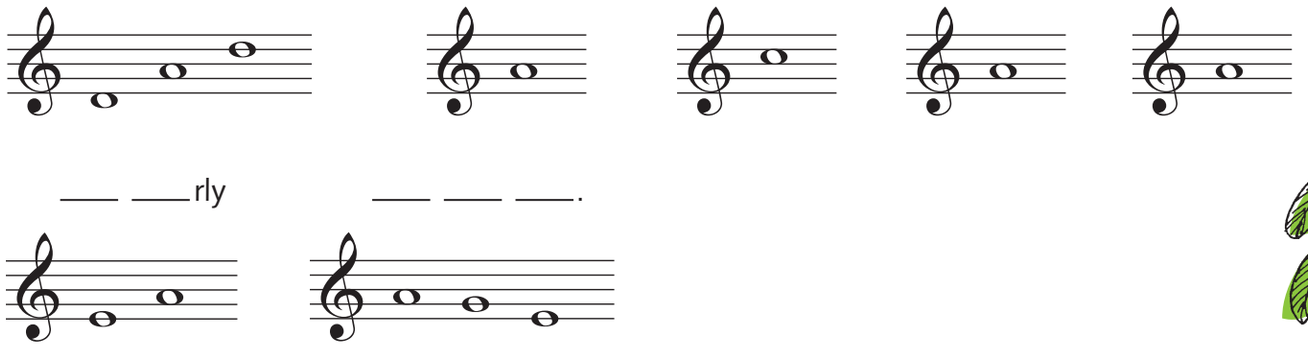

Mozart's ___ ___ ___ taught him to pl ___ y musi ___ ___ t ___ n

___ ___rly ___ ___ ___.

Beethoven w___ s ___ ___ ___ ___, but still wrot ___ m___ny

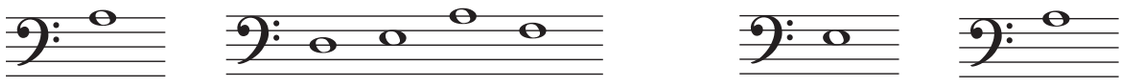

___r___ ___t pi ___ ___ ___s of musi ___.

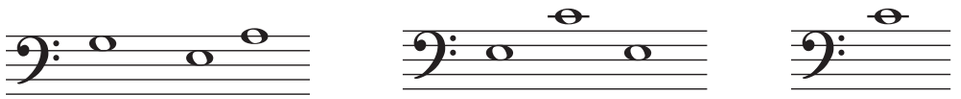

Schubert ___i ___ ___ young, ___n___ his ___ ri ___ n ___s

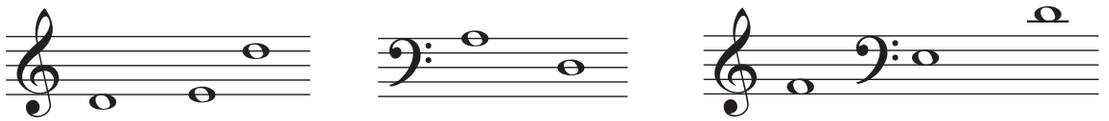

w___ r ___ v ___ry s___ ___.

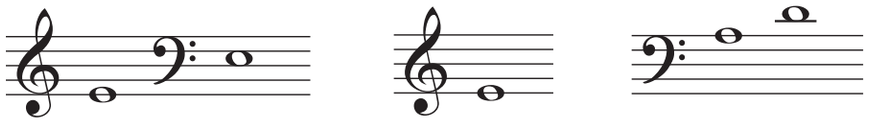

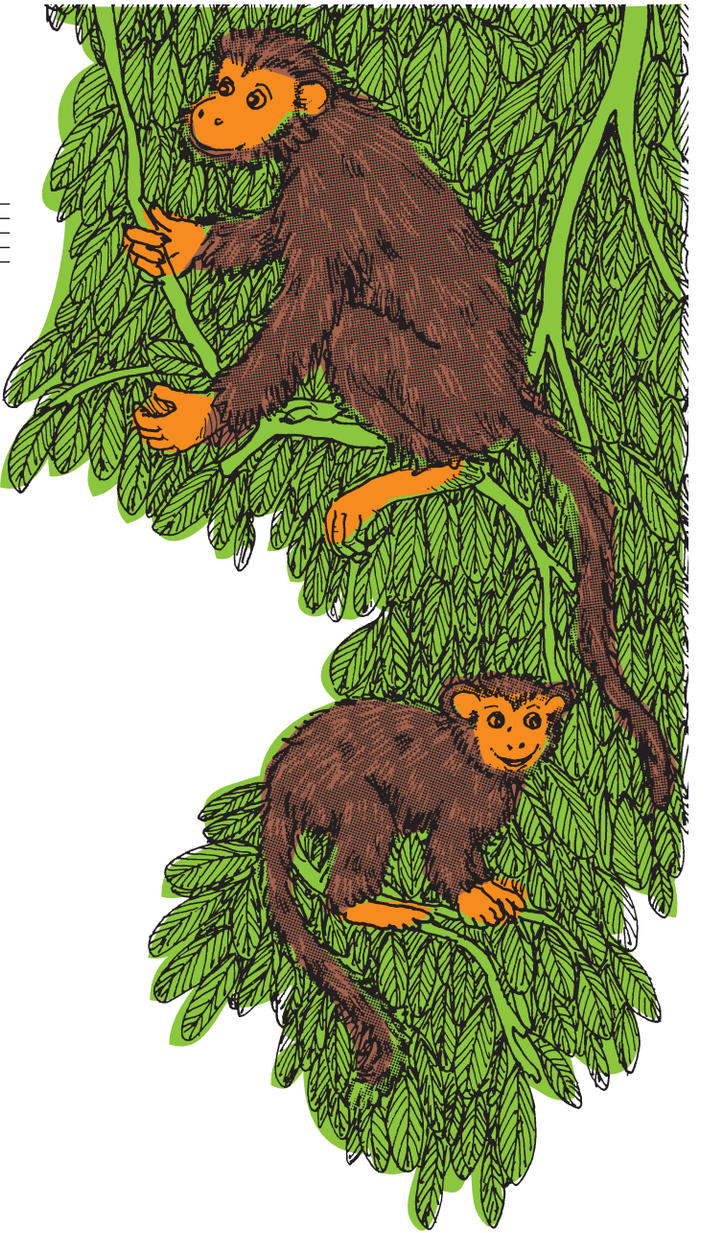