Lesson Book: pages 10–11

Note and Interval Review

1.

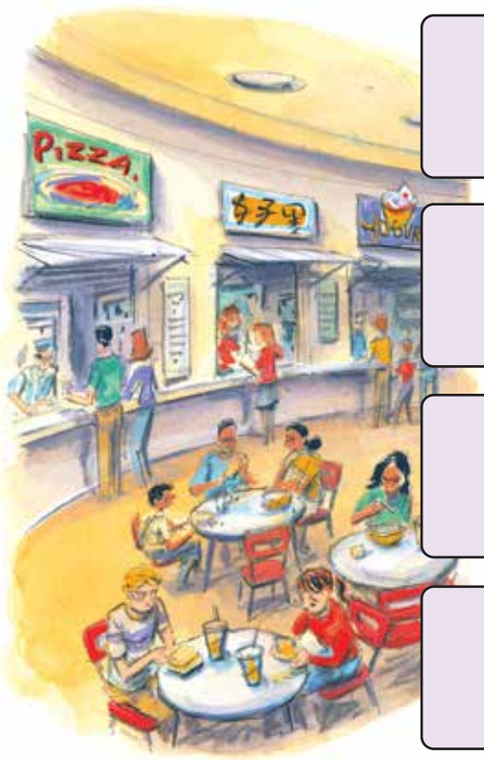

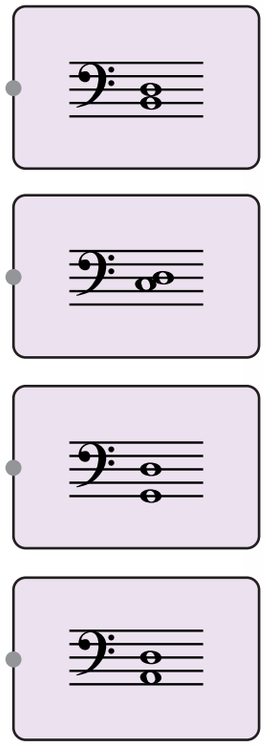

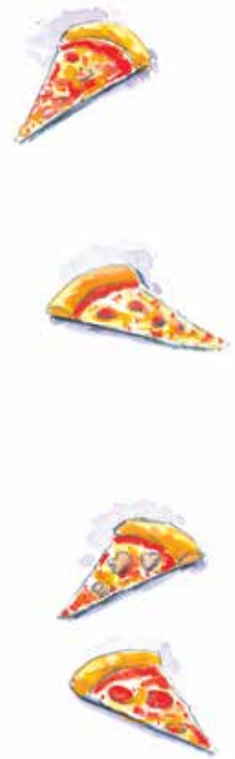

Draw lines to connect the intervals to the matching note names.
   Then, write the interval name (2nd, 3rd, 4th, 5th) on the line.

D C

D B

D A

D G

2. Name each note. Then, play and count aloud.

a. 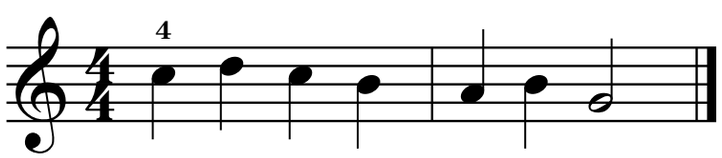

These are melodic / harmonic intervals. *(Circle one.)*

b. 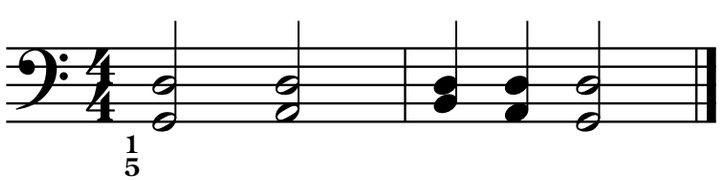

These are melodic / harmonic intervals. *(Circle one.)*

3.

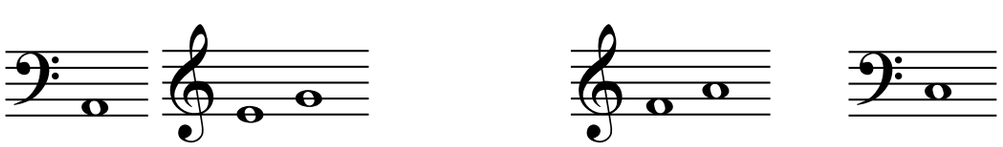

Name the notes to fill in the missing letters of this term from the music dictionary.

___ll ___ ___ro = ___ ___st, qui___kly

Lesson Book: page 15

More About the I Chord in the C 5-Finger Pattern

1. Name each note in the C 5-finger patterns. Then, circle the notes that form the C chord (**I**).

a.

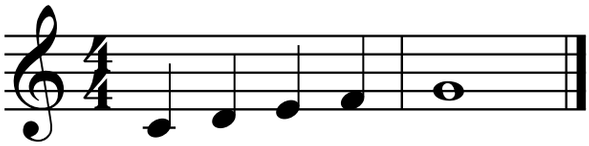

___ ___ ___ ___ ___

b.

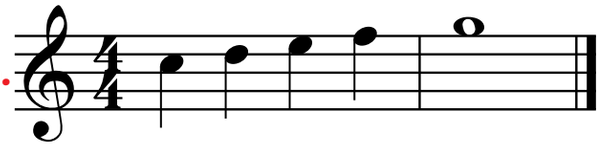

___ ___ ___ ___ ___

c.

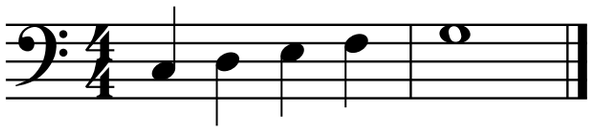

___ ___ ___ ___ ___

2. Name the notes to fill in the missing letters for the terms from the music dictionary.

a.

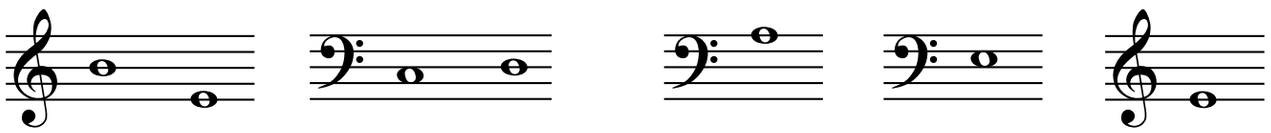

___rok___n ___hor___ = pl___y on___ not___

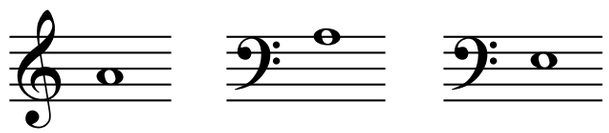

___t ___ tim___

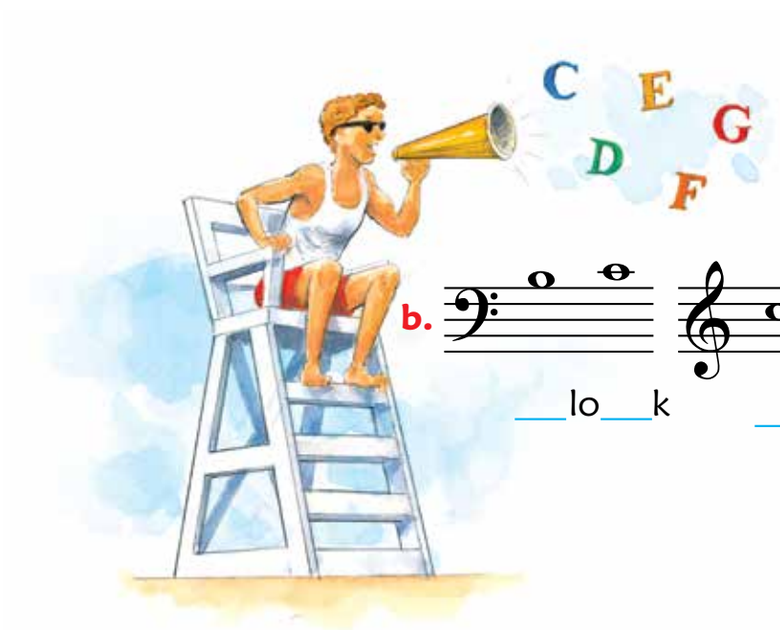

b.

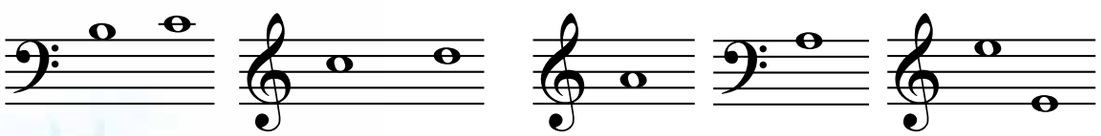

___lo___k ___hor___ = pl___y ___ll thr___ ___

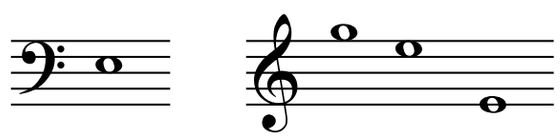

not___s to___ ___th___r

3. Draw one more C block chord and one more C broken chord.

Block chord

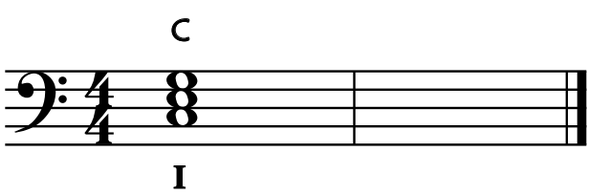

Broken chord

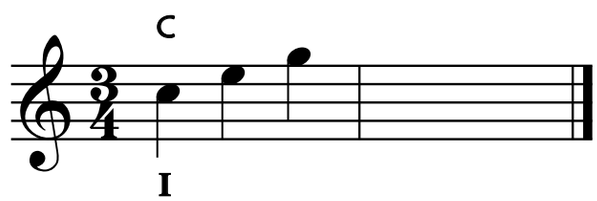

Lesson Book: page 26

Natural Sign and Note Review

1.

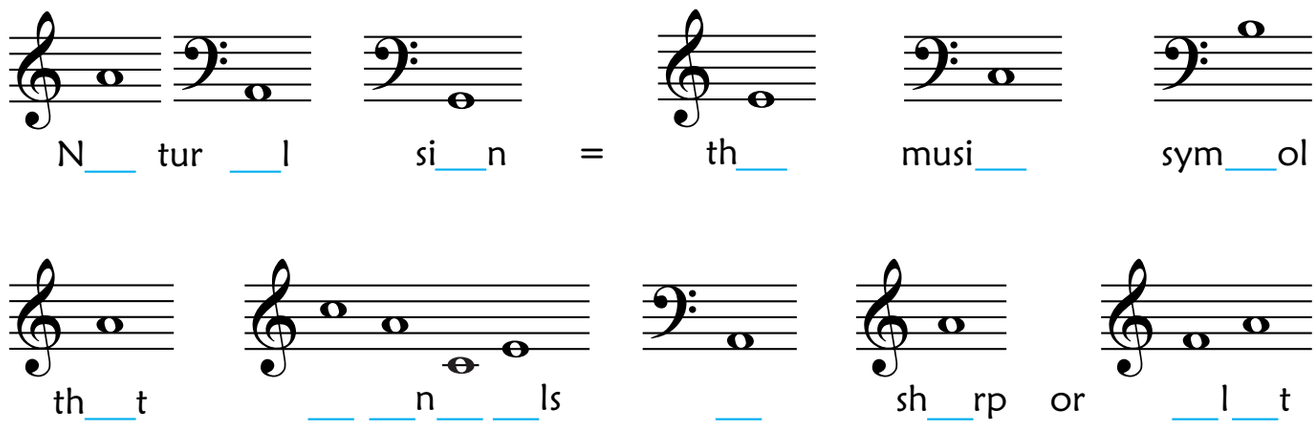

Name the notes to fill in the missing letters for the definition of the *natural sign*.

2.

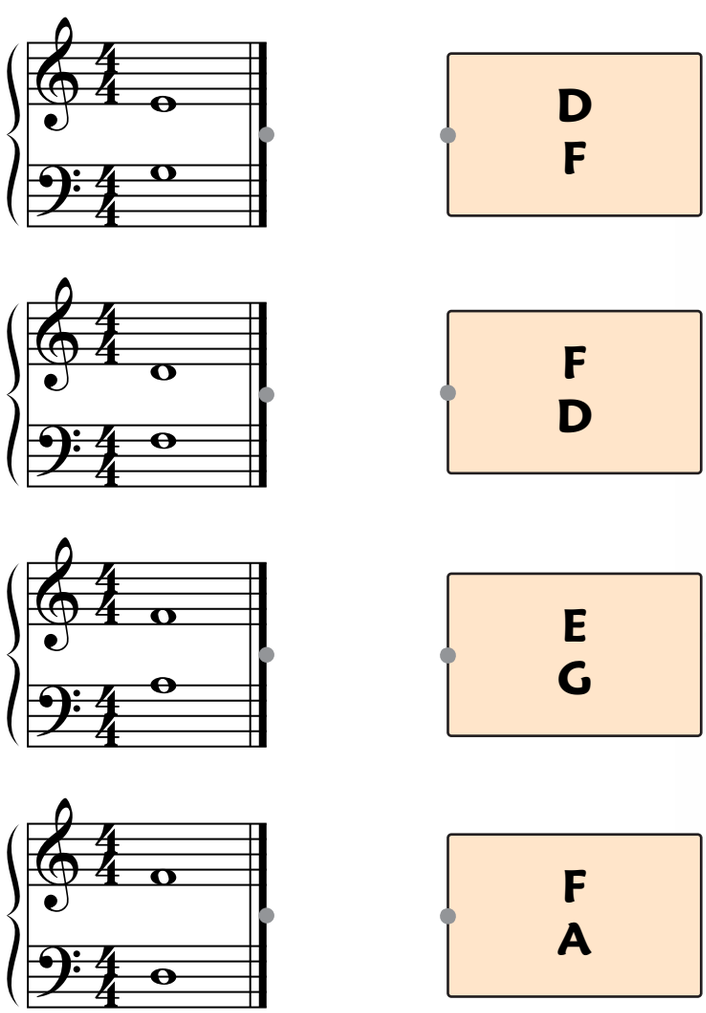

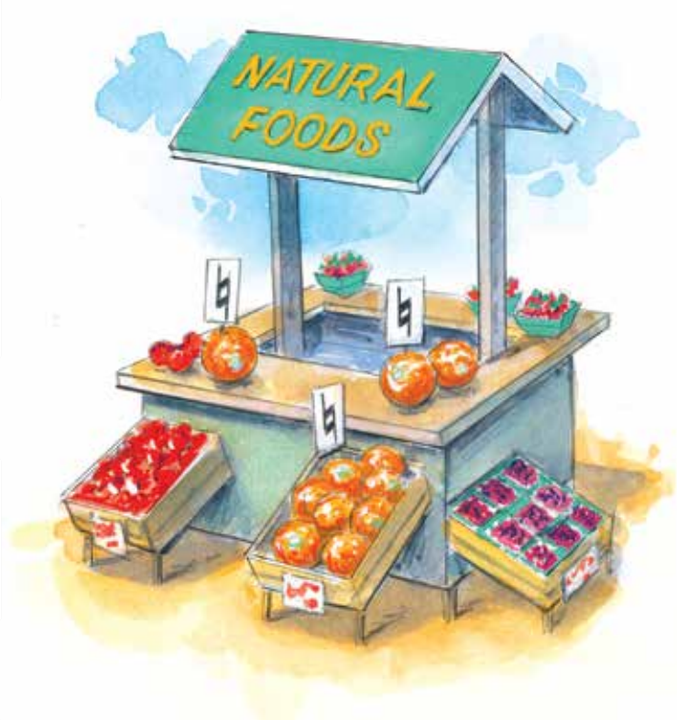

Draw lines to connect the notes to the matching note names.

Lesson Book: page 39

D and A Major 5-Finger Patterns

1.

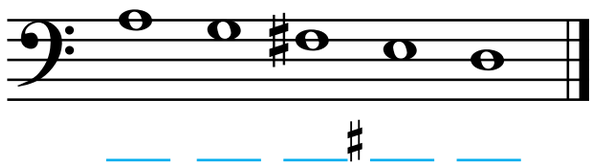

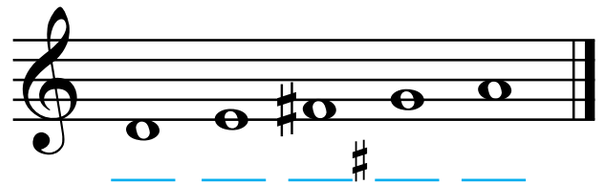

Name each note in the descending and ascending D major 5-finger patterns.

2.

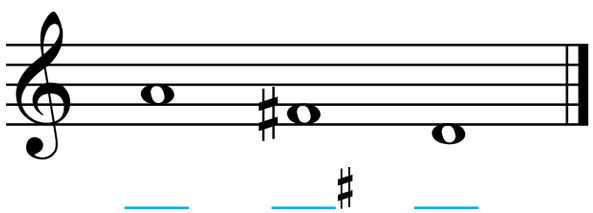

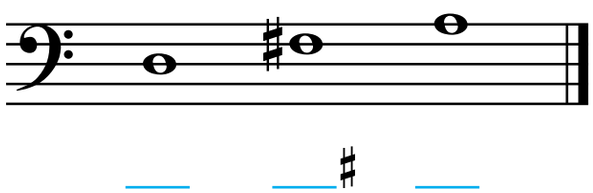

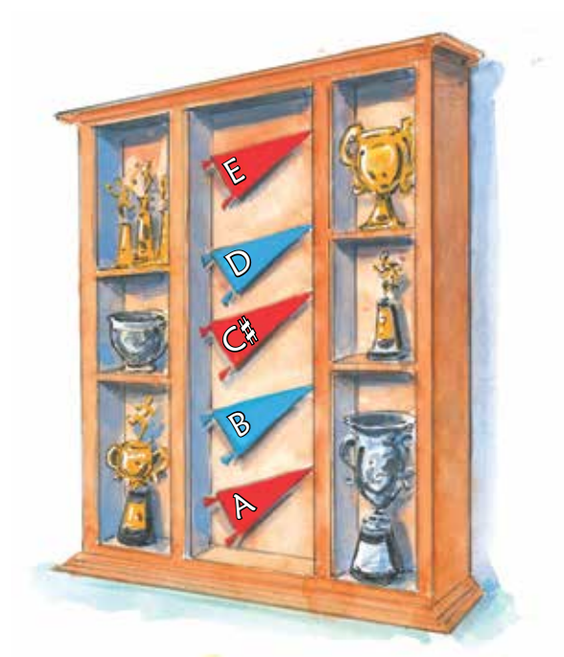

Name each note in the descending and ascending D major broken chords.

3.

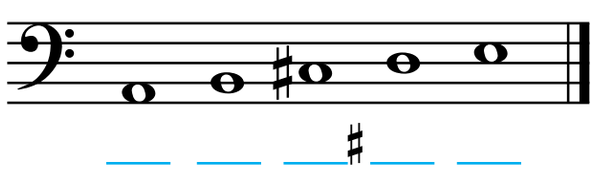

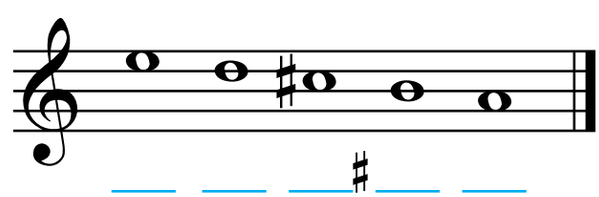

Name each note in the ascending and descending A major 5-finger patterns.

4.

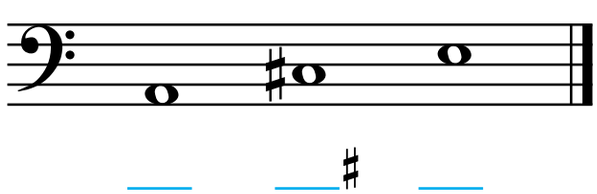

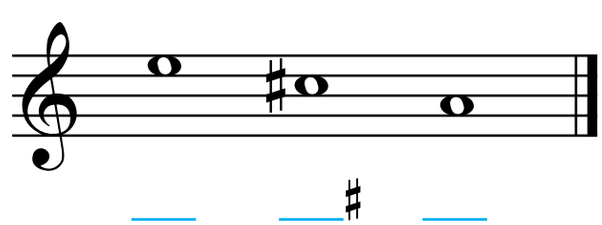

Name each note in the ascending and descending A major broken chords.